1. SINIF

Adı Soyadı : .....

Numarası : .....

Konu: Onluk ve Birlikleri Tanıyalım 1

A) Aşağıdaki nesne grupların sayarak 1 0 nesneyi kutu içine alıp bir onluk oluşturunuz. Noktalı yerleri örnekteki gibi yazınız

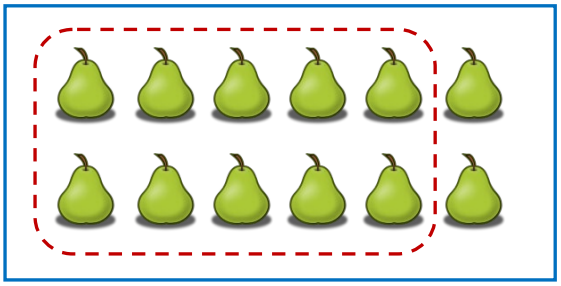

1 onluk 2 birlik

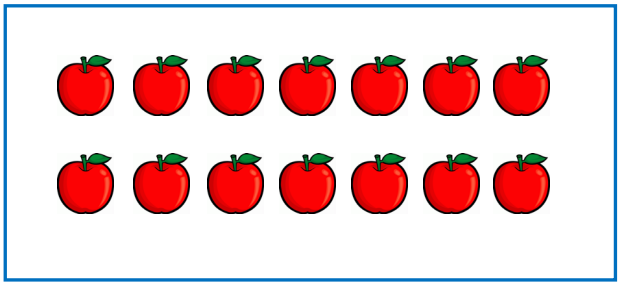

..... onluk ..... birlik

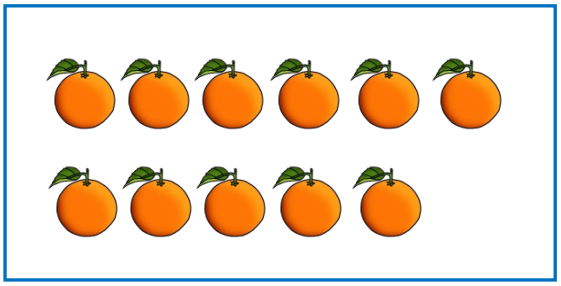

..... onluk ..... birlik

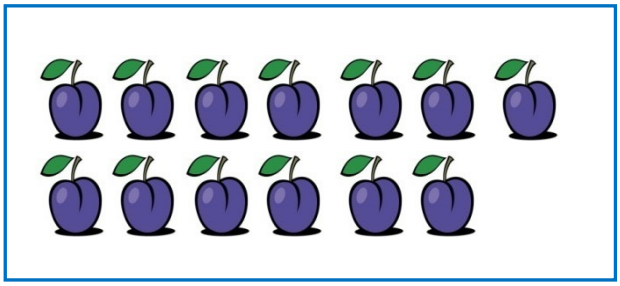

..... onluk ..... birlik

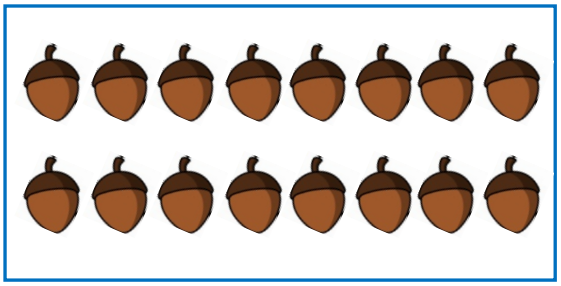

..... onluk ..... birlik

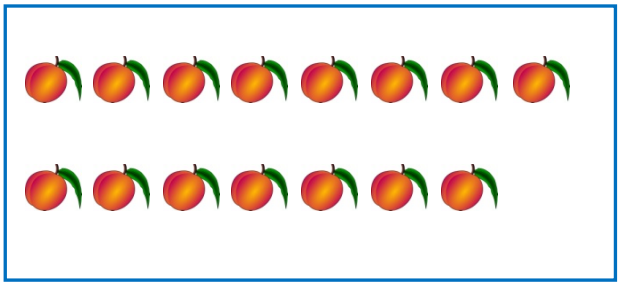

..... onluk ..... birlik

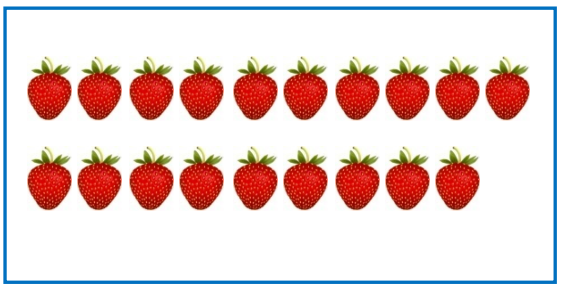

..... onluk ..... birlik

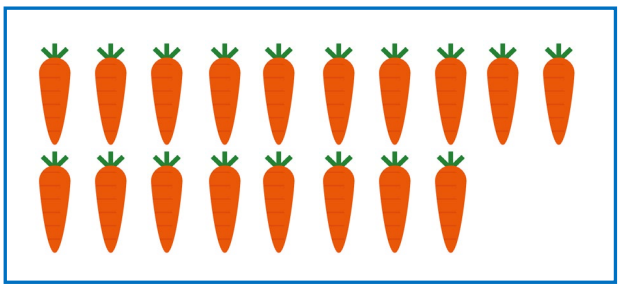

..... onluk ..... birlik

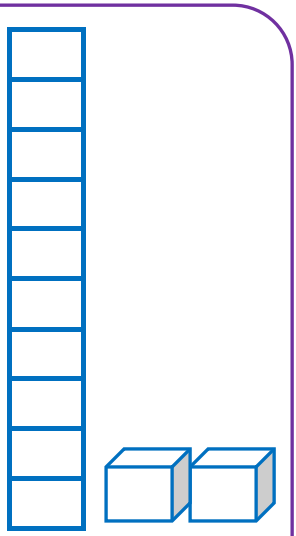

B) Aşağıdaki örneği inceleyerek tablolarda verilen boşlukları yazalım.

1 onluk 2

1 2

On iki

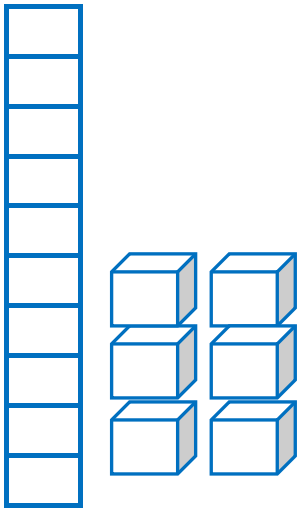

..... onluk .... birlik

.....

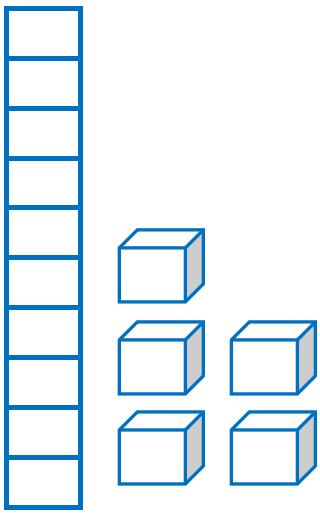

..... onluk ..... birlik

.....

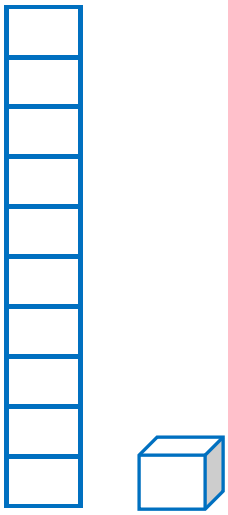

....onluk.....birlik

.....

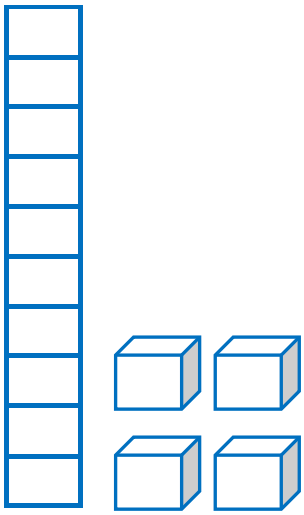

.... onluk .... birlik

.....

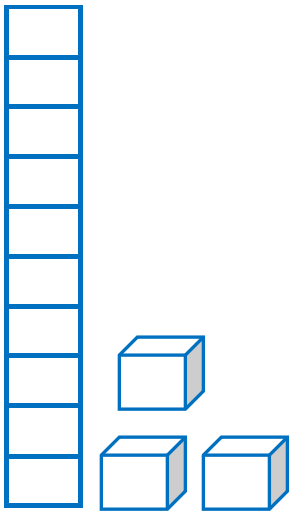

..... onluk .... birlik

.....